Picture Additions

Name _____

Solve these additions. Write the numbers in the boxes.

0 1 2 3 4 5 6 7 8 9 10

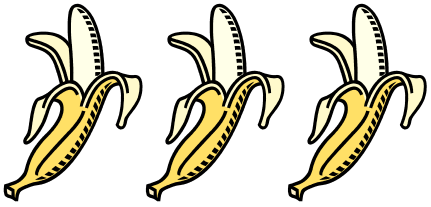

and

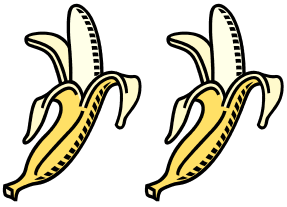

is

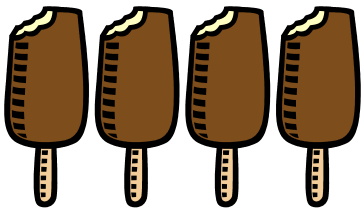

and

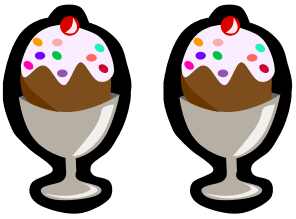

is

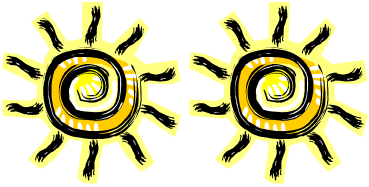

and

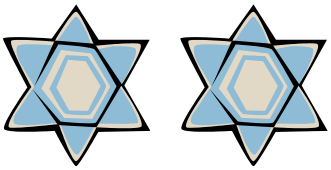

is

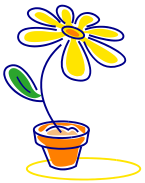

and

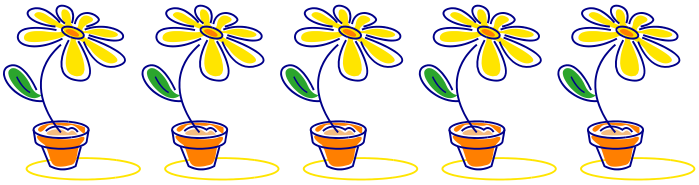

is