NAME:

Comparing numbers to say which one is bigger.

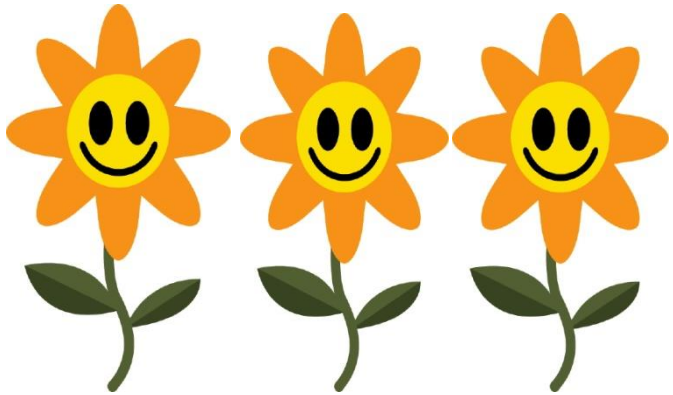

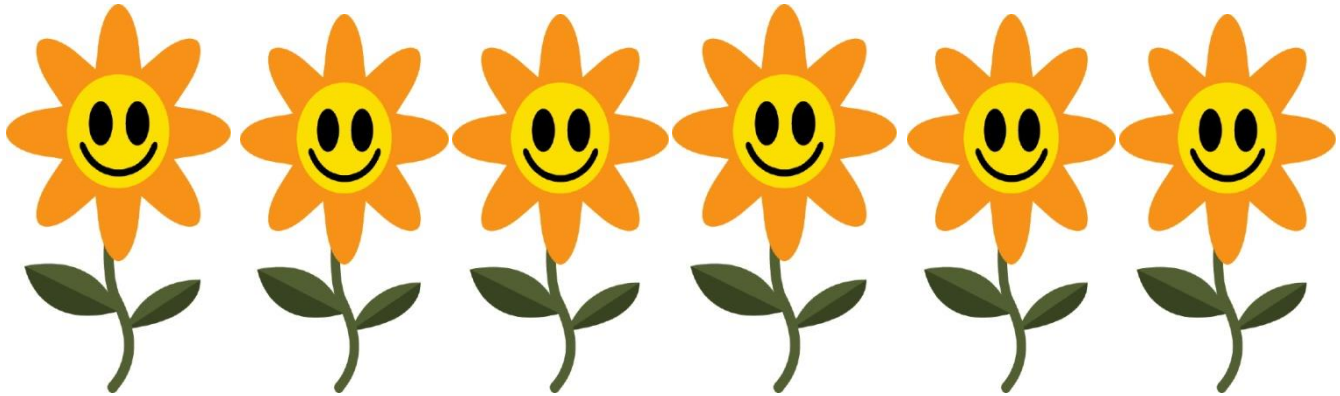

Count the flowers in each row and write the answers in the boxes. Then circle the bigger number.

NAME:

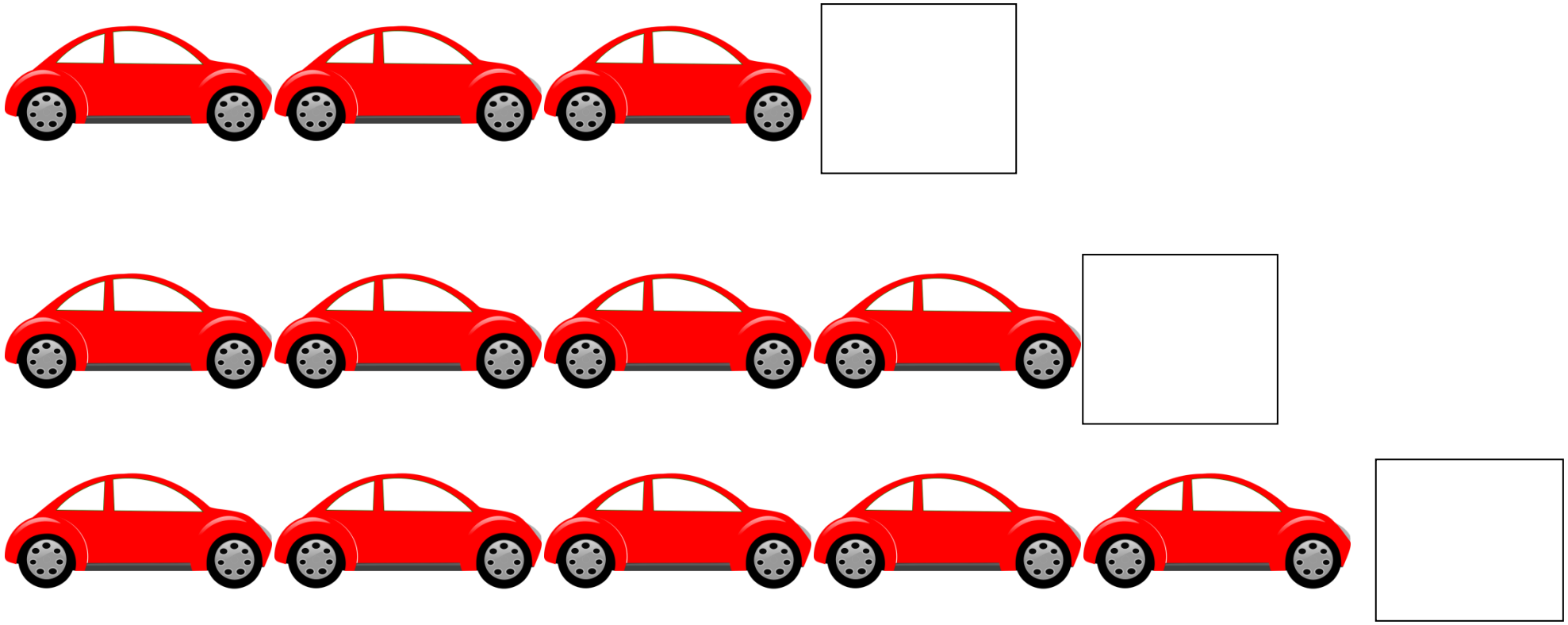

Count the cars in each row and write the answers in the boxes. Then circle the bigger number.

NAME:

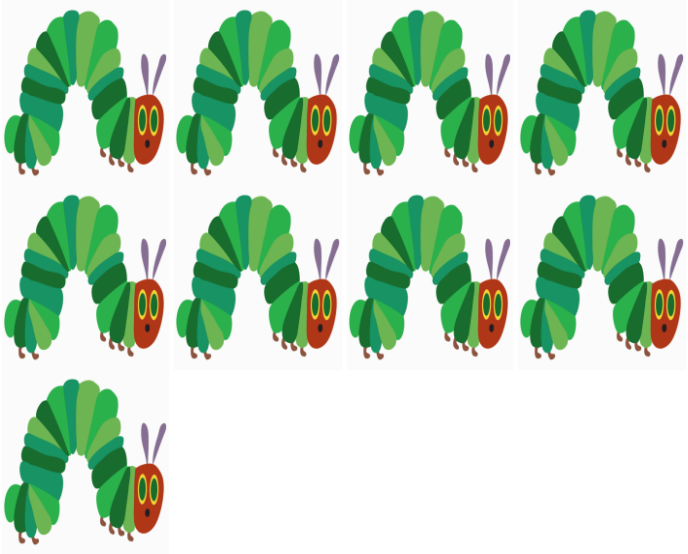

Count the caterpillars in each box and put a circle around the bigger number.

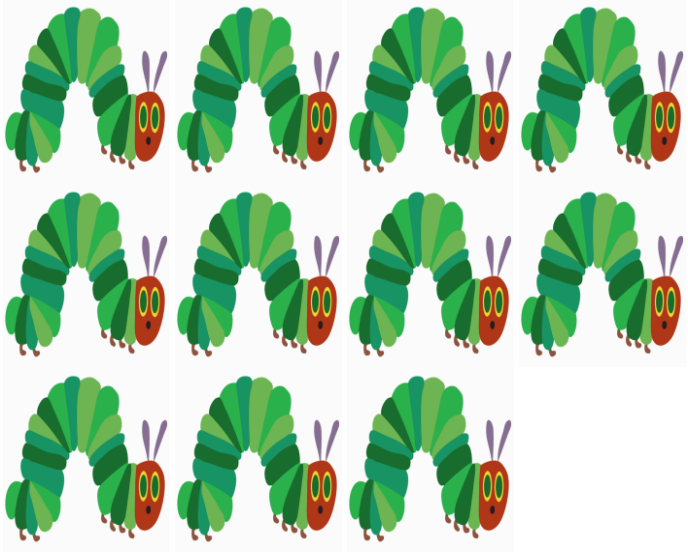

How many caterpillars are in this box?

Total=

How many caterpillars are in this box?

Total=

NAME:

Count the butterflies in each box and put a circle around the bigger number.

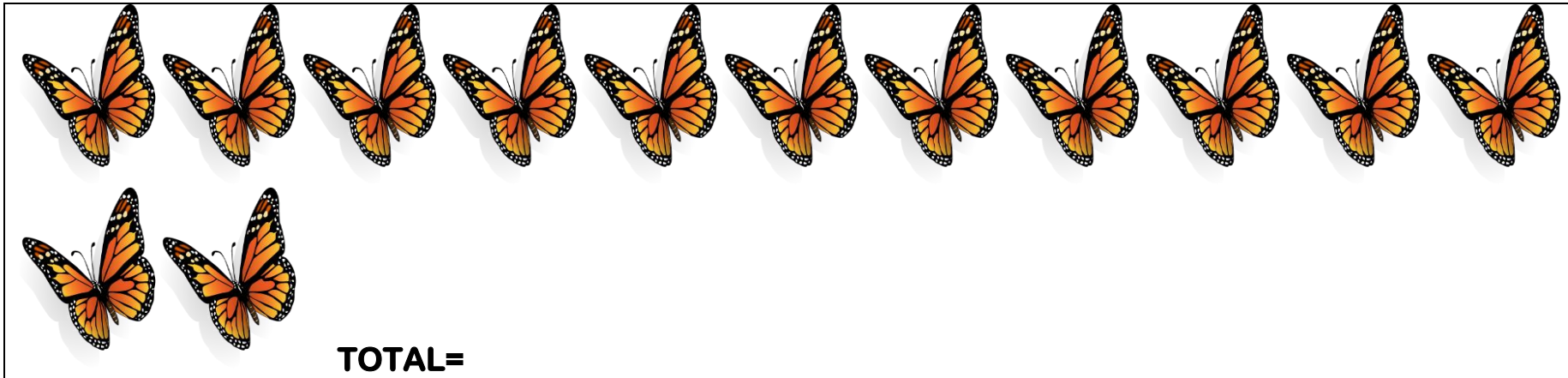

TOTAL=

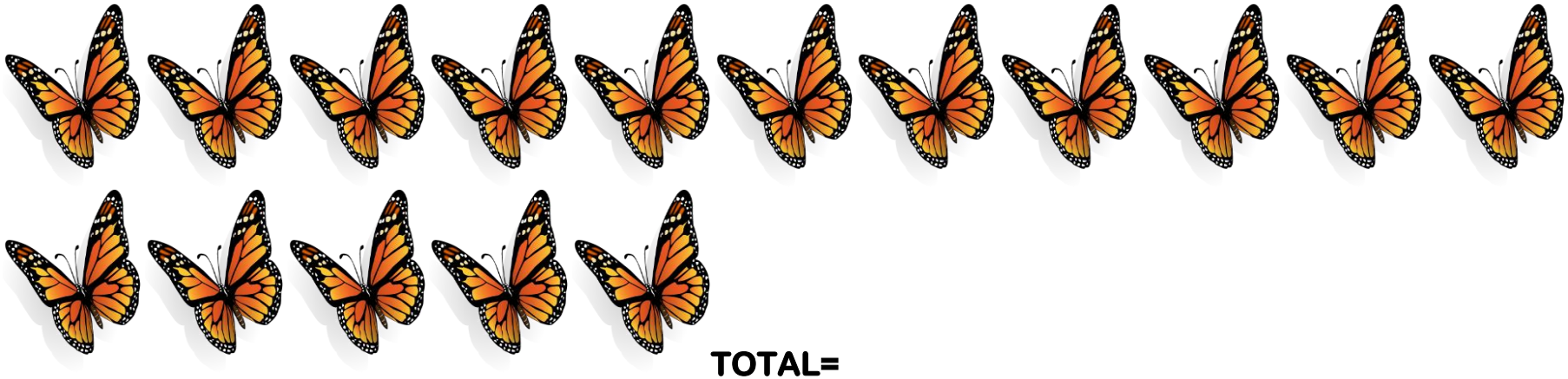

TOTAL=

NAME:

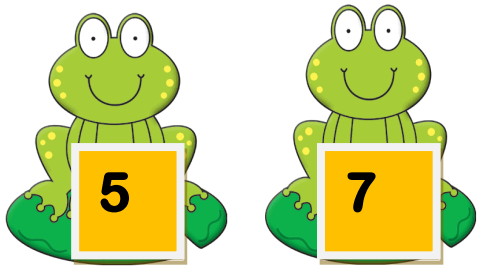

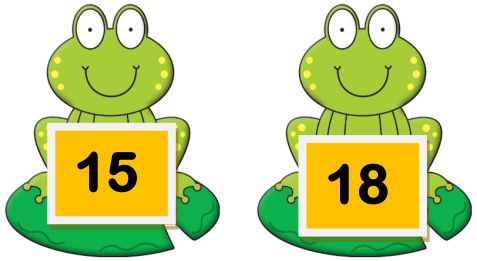

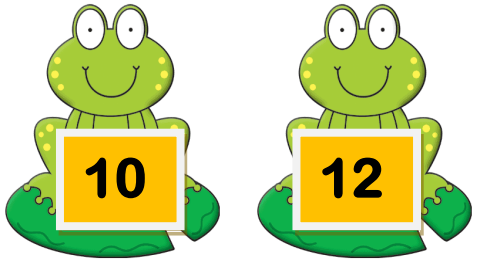

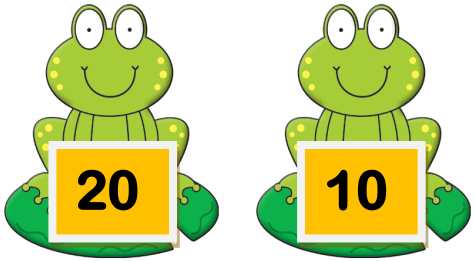

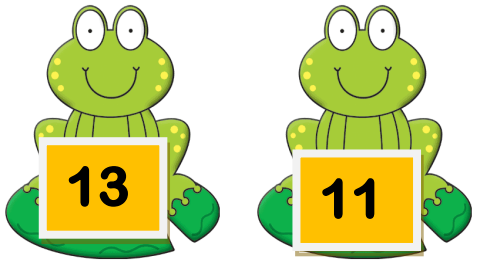

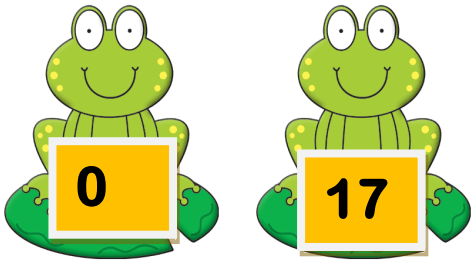

Put a circle around the frog that is holding the bigger number.

NAME:

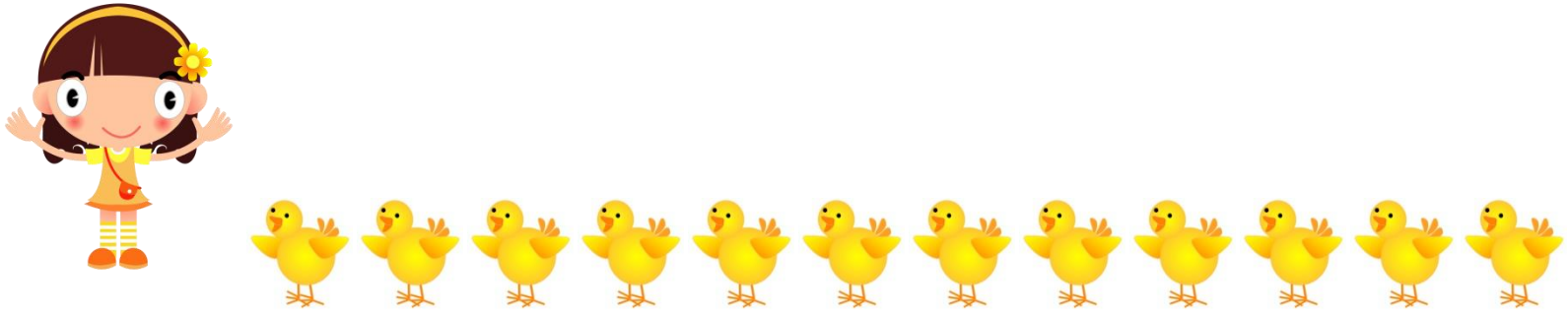

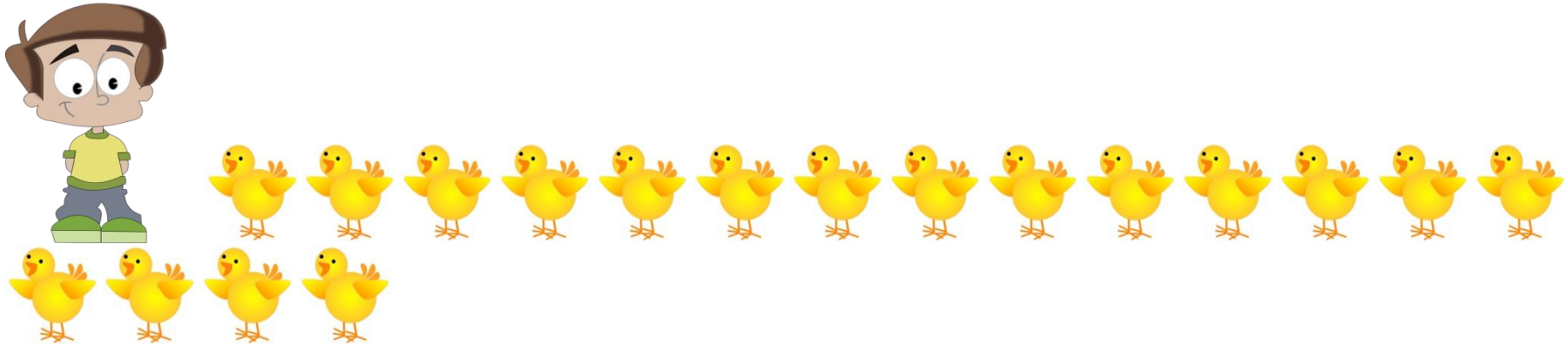

Molly and Tom are friends. Both of their chickens gave birth to cute little chicks. Count the number of chicks Molly has and count the number of chicks Tom has. Then answer the questions below.

How many chicks does Molly have?

How many chicks does Tom have?

Who has more chicks?

Which number is bigger?

NAME: